AREA WORKSHEET

1. Find the area:

1.

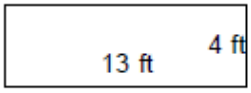

2.

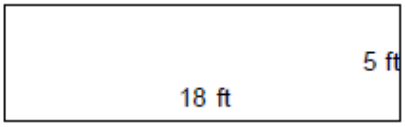

3.

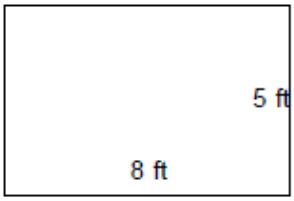

4.

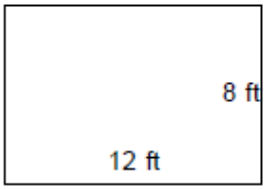

5.

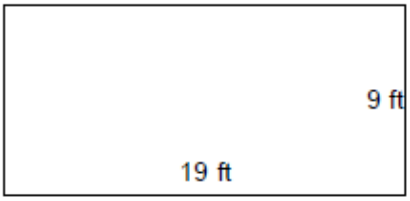

6.

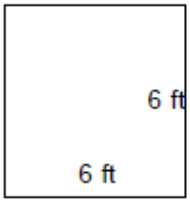

7.

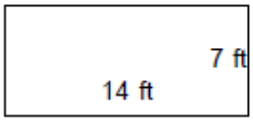

8.

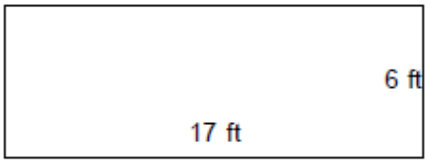

2. Find the area of a rectangle of length 24 cm and breadth 13 cm.

3. Find the area of a square of side 40 cm.

4. Find the area of a square of side 2 m.

5. Find the area of a rectangular field whose length is 10 m and breadth is 7 m.

6. Calculate the **area** of a square patch of grass of side 6 cm.

7. Find the area of a rectangle when:

(a) length = 3 m, breadth = 8 m.

(b) length = 8 m breadth = 2 m.

8. Find the area of a rectangle of length 78 mm and breadth 26 mm.

9. Find the area of a Square when:

(a) Side = 3 m

(b) Side = 8 m

10. Calculate the **area** of a square ground of side 9 m.

SUCHI BANSAL

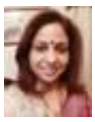